Name: _____ Date: _____

Geometry - Symmetry

1) Select the shape that IS symmetric:

a. 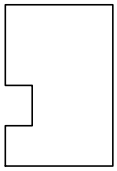

b. 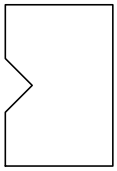

c. 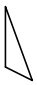

d. 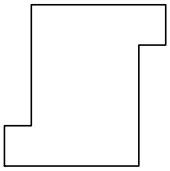

2) Select the shape that IS symmetric:

a. 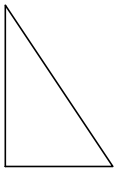

b. 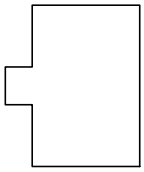

c. 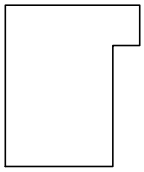

d. 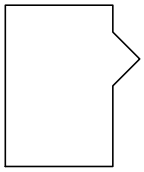

3) Select the shape that IS symmetric:

a. 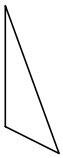

b. 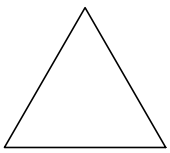

c. 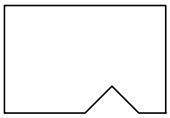

d. 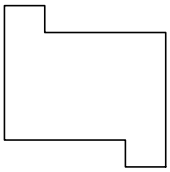

4) Select the shape that IS NOT symmetrical:

a. 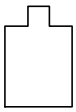

b. 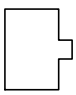

c. 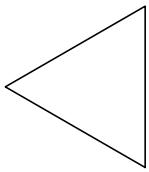

d. 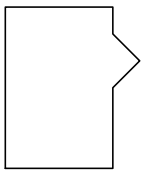

Name: _____ Date: _____

Geometry - Symmetry

1) Select the shape that IS symmetric:

a.

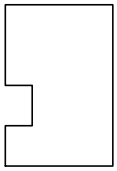

b.

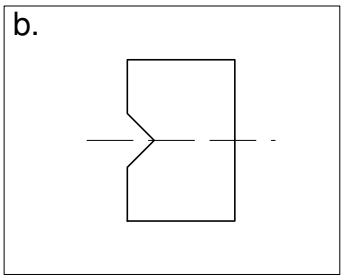

c.

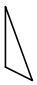

d.

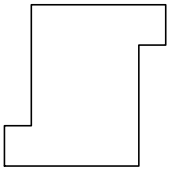

2) Select the shape that IS symmetric:

a.

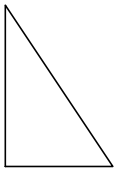

b.

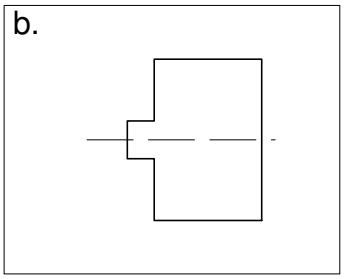

c.

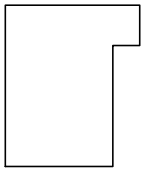

d.

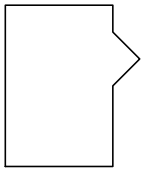

3) Select the shape that IS symmetric:

a.

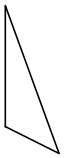

b.

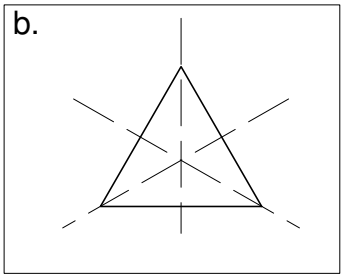

c.

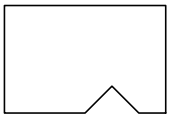

d.

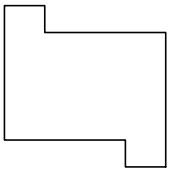

4) Select the shape that IS NOT symmetrical:

a.

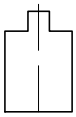

b.

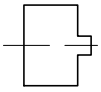

c.

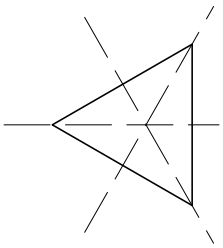

d.

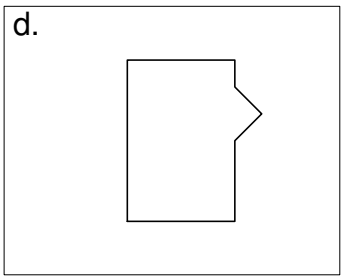